Name: _____

Daily Math Practice

C

001

Math Buzz

Fill in the missing numbers.

278, _____, 280, _____, 282

_____, 516, _____, 518, _____

953, _____, 955, _____, 957

Add.

$$\begin{array}{r} 36 \\ +\ 49 \\ \hline \end{array} \qquad \begin{array}{r} 820 \\ +\ 398 \\ \hline \end{array}$$

625 + 67 = _____

Write the value of each coin. ***Make sure to use the cent (¢) sign***

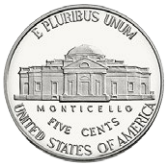

_____

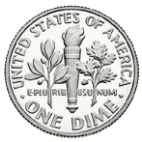

_____

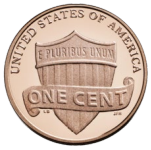

_____

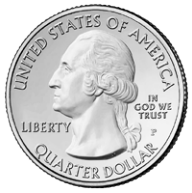

_____

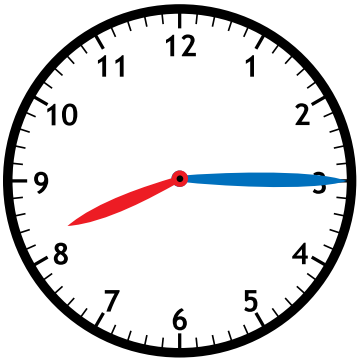

Circle the digital clock that shows the same time as the analog clock.

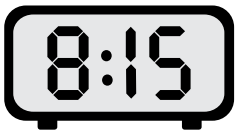

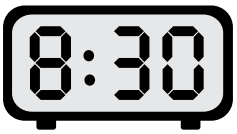

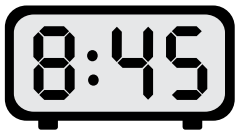

Grove Elementary's basketball team lost their game on Friday by 15 points. If the winning team had 62 points, how many points did Grove Elementary have?

Show your work

answer: _____ **points**

Name: _____

Daily Math Practice

C

002

Math Buzz

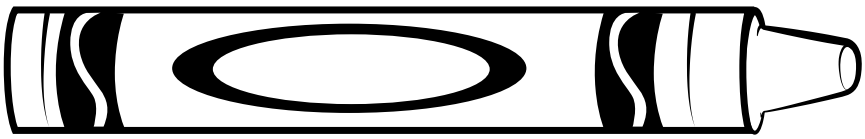

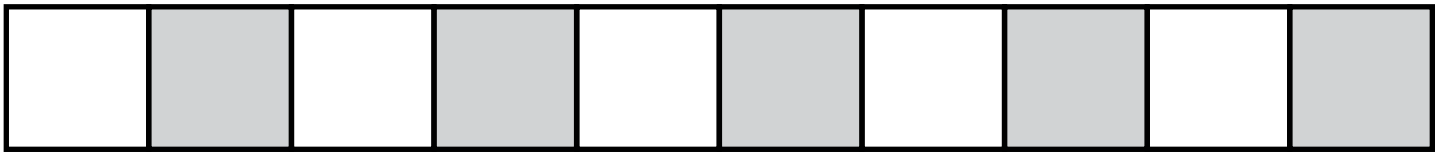

How many squares long is the crayon?

answer: _____ **squares**

Subtract.

$$\begin{array}{r} 91 \\ -\ 54 \\ \hline \end{array} \qquad \begin{array}{r} 625 \\ -\ 208 \\ \hline \end{array}$$

546 − 355 = _____

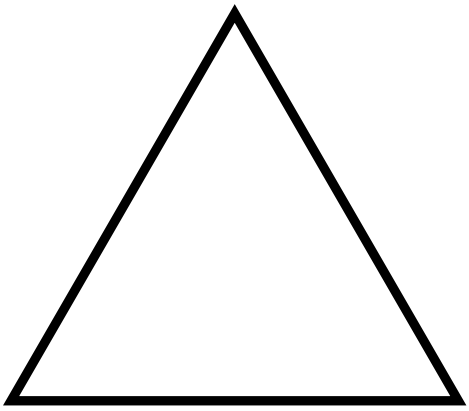

How many sides?

answer: _____

How many angles?

answer: _____

Count by 5s.

105, _____, 115, _____, 125

450, _____, _____, 465, 470

775, 780, _____, _____, 795

There are 47 girls and 53 boys in third grade at Westwood Elementary School. How many third grade students are there in all?

Show your work

answer: _____ **students**

Name: _____

Daily Math Practice

C

003

Math Buzz

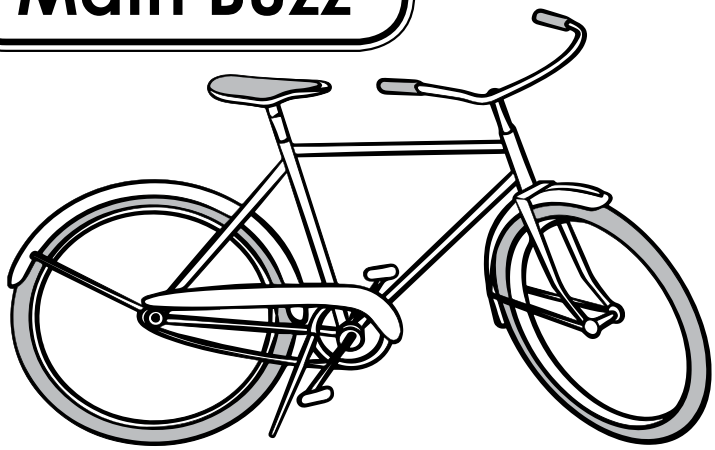

About how long is a bicycle?

5 inches **5 feet**

Add.

54	25
36	67
90	10
+ 29	+ 44

62 + 48 + 81 = _____

Moira has 2 quarters, 1 dime, 3 nickels, and 6 pennies. How much money does she have?

Show your work

answer: _____ ¢

Count by 10s.

310, _____, 330, _____, 350

640, _____, _____, 670, 680

860, 870, _____, _____, 900

Books Read Over the Summer	
Kamari	
Daxton	
Elyse	
Zara	

Each = 1 book

Who read the most books?

answer: _____

Who read the fewest books?

answer: _____

Name: _____

Daily Math Practice

C

004

Math Buzz

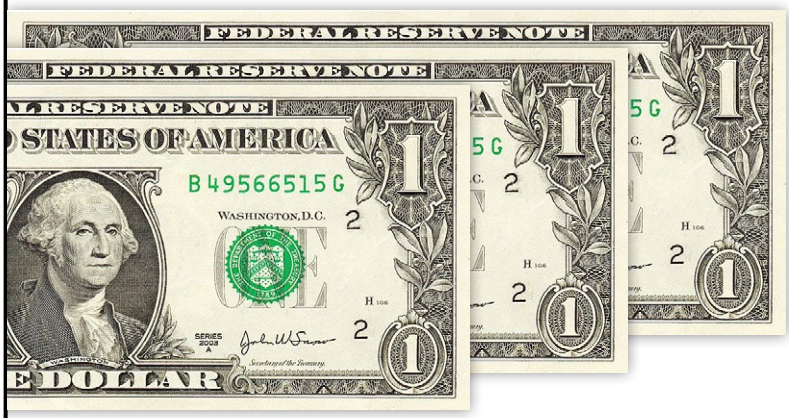

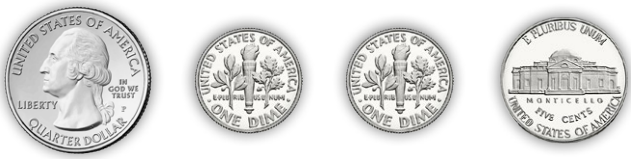

How much money is shown?

answer: _____

Count by 100s.

100, _____, 300, _____, 500

_____, 400, _____, 600, _____

500, _____, 700, _____, 900

214

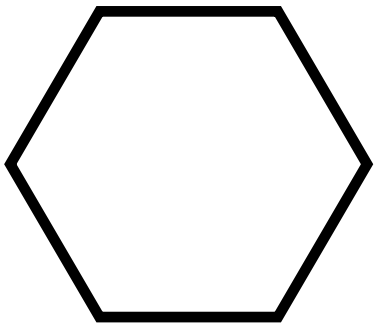

Add 10	Add 100

How many sides?

answer: _____

How many angles?

answer: _____

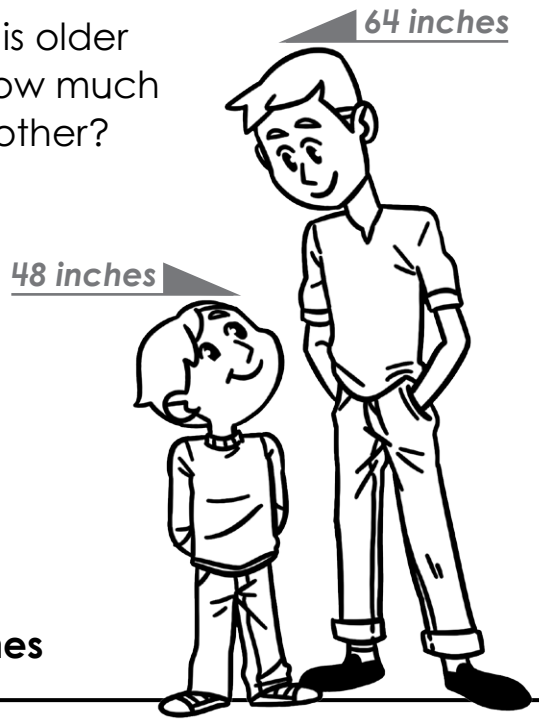

Quinton is 48 inches tall. His older brother is 64 inches tall. How much taller is Quinton's older brother?

Show your work

answer: _____ **inches**

Name: _____

Daily Math Practice

C

005

Math Buzz

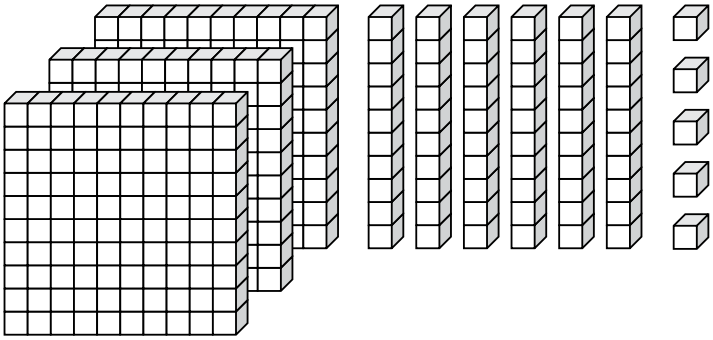

Count the blocks.

What number is shown?

Hundreds	Tens	Ones

958

Subtract 10	Subtract 100

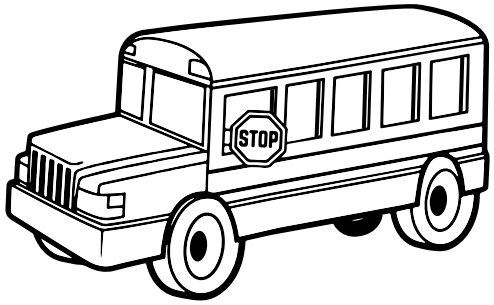

About how long is a real school bus?

12 centimeters **12 meters**

Gino had 89¢. He used one quarter to buy a gumball. How much money does Gino have left?

Show your work

answer: _____ ¢

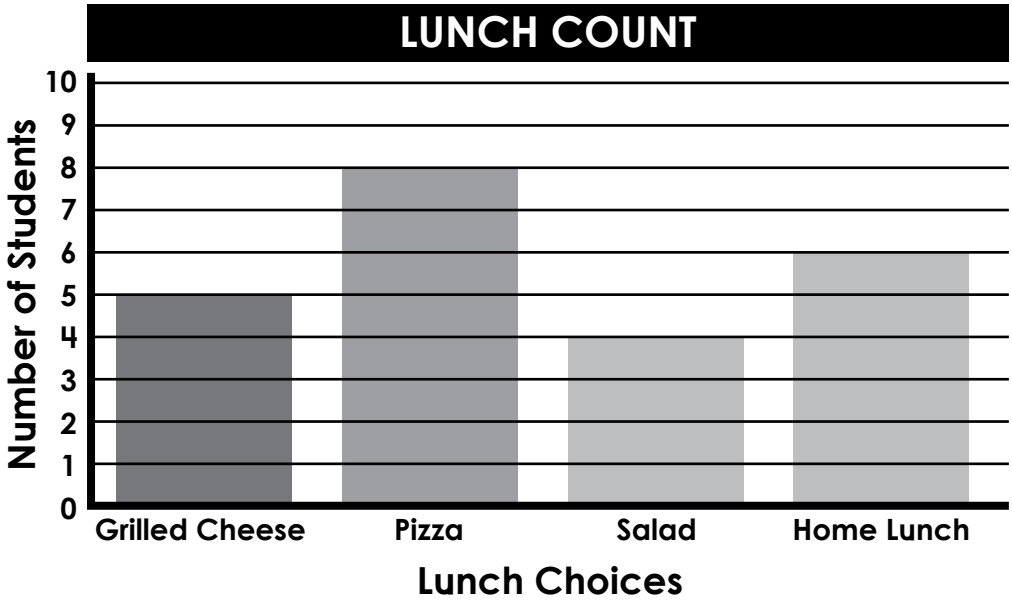

Which lunch choice has the most? _____

Which lunch choice has the least? _____

Math Buzz ANSWERS

Daily Math Practice C 001 - 005

Fill in the missing numbers.

278, 279, 280, 281, 282

515, 516, 517, 518, 519

953, 954, 955, 956, 957

Add.

$$\begin{array}{r} {}^{1}\,36 \\ +\ 49 \\ \hline 85 \end{array} \qquad \begin{array}{r} {}^{1}\,820 \\ +\ 398 \\ \hline 1{,}218 \end{array}$$

625 + 67 = 692

Write the value of each coin.

5¢ 10¢ 1¢ 25¢

Circle the digital clock that shows the same time as the analog clock.

8:15 8:30 8:45

Grove Elementary's basketball team lost their game on Friday by 15 points. If the winning team had 62 points, how many points did Grove Elementary have?

62 − 15 = 47

answer: 47 points

How many squares long is the crayon?

answer: 6 squares

Subtract.

$$\begin{array}{r} {}^{8}\,\cancel{9}\,{}^{11}\cancel{1} \\ -\ 54 \\ \hline 37 \end{array} \qquad \begin{array}{r} {}^{1}\,6\,{}^{1}\cancel{2}\,{}^{15}\cancel{5} \\ -\ 208 \\ \hline 417 \end{array}$$

546 − 355 = 191

How many sides?

answer: 3

How many angles?

answer: 3

Count by 5s.

105, 110, 115, 120, 125

450, 455, 460, 465, 470

775, 780, 785, 790, 795

There are 47 girls and 53 boys in third grade at Westwood Elementary School. How many third grade students are there in all?

47 + 53 = 100

answer: 100 students

About how long is a bicycle?

5 inches 5 feet

Add.

$$\begin{array}{r} {}^{1}\,54 \\ 36 \\ 90 \\ +\ 29 \\ \hline 209 \end{array} \qquad \begin{array}{r} {}^{1}\,25 \\ 67 \\ 10 \\ +\ 44 \\ \hline 146 \end{array}$$

62 + 48 + 81 = 191

Moira has 2 quarters, 1 dime, 3 nickels, and 6 pennies. How much money does she have?

25¢ 25¢ 10¢ 5¢ 1¢ 1¢ 1¢ 5¢ 1¢ 1¢ 1¢ 5¢

answer: 81 ¢

Count by 10s.

310, 320, 330, 340, 350

640, 650, 660, 670, 680

860, 870, 880, 890, 900

Books Read Over the Summer	
Kamari	
Daxton	
Elyse	
Zara	

Who read the most books?

answer: Zara

Who read the fewest books?

answer: Daxton

How much money is shown?

answer: $3.50

Count by 100s.

100, 200, 300, 400, 500

300, 400, 500, 600, 700

500, 600, 700, 800, 900

214

Add 10	Add 100
224	314

How many sides?

answer: 6

How many angles?

answer: 6

Quinton is 48 inches tall. His older brother is 64 inches tall. How much taller is Quinton's older brother?

64 − 48 = 16

answer: 16 inches

Count the blocks.

What number is shown?

Hundreds	Tens	Ones
3	6	5

958

Subtract 10	Subtract 100
948	858

About how long is a real school bus?

12 centimeters 12 meters

Gino had 89¢. He used one quarter to buy a gumball. How much money does Gino have left?

89¢ − 25¢ = 64¢

answer: 64 ¢

LUNCH COUNT

Number of Students: 0, 1, 2, 3, 4, 5, 6, 7, 8, 9, 10

Grilled Cheese, Pizza, Salad, Home Lunch

Lunch Choices

Which lunch choice has the most? Pizza

Which lunch choice has the least? Salad